Name ..... Date .....

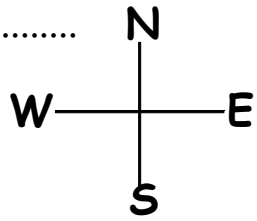

Mouse hunt!

Look at this grid. The cat wants to get to the mice. Write down the cat's moves using compass point directions.

						mouse 2	
			mouse 4				
mouse 1							
						mouse 3	
	mouse 5						

cat to mouse 1 .....

cat to mouse 2 .....

cat to mouse 3 .....

cat to mouse 4 .....

cat to mouse 5 .....

The cat is tired out. How does he get to his bed?

cat to his bed .....